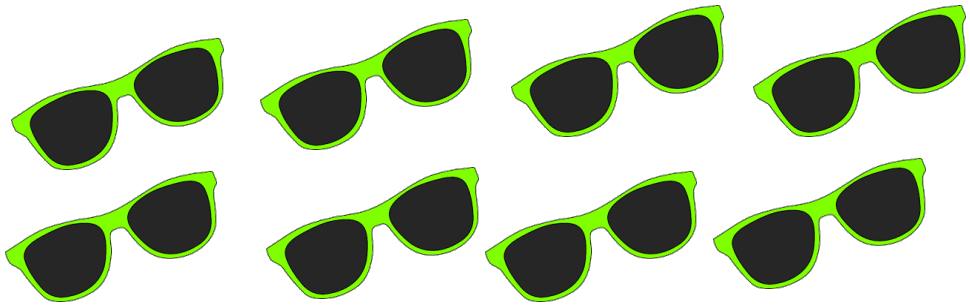

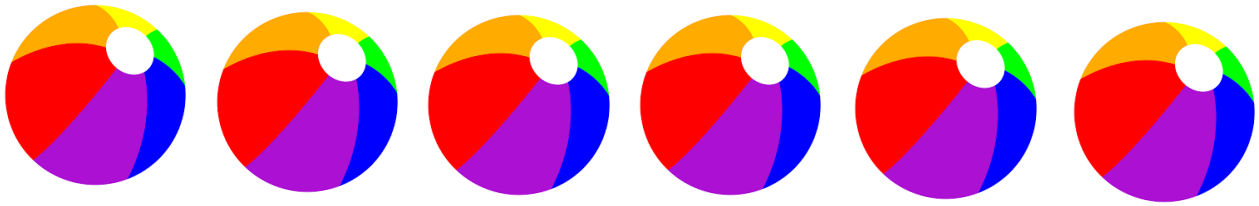

How many 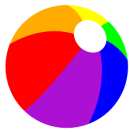 _____

How many 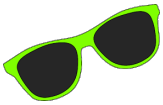 _____

How many more _____

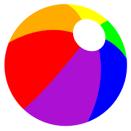

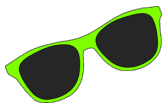

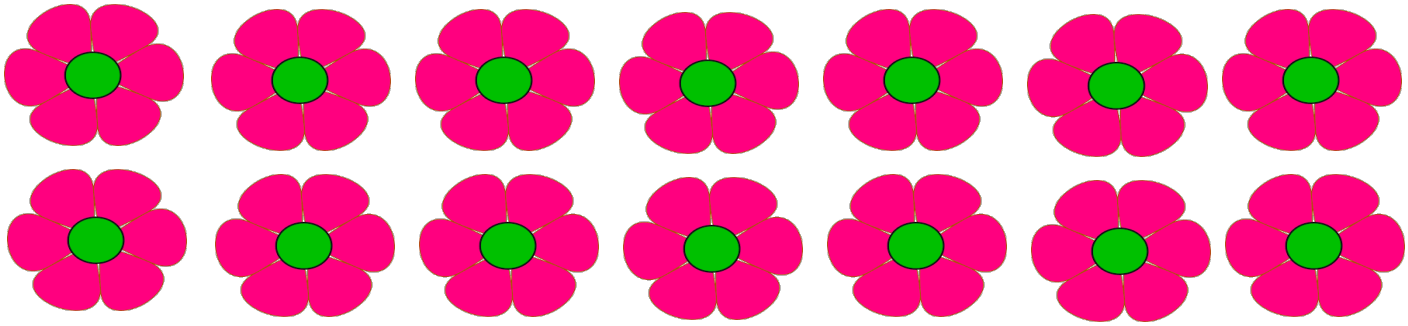

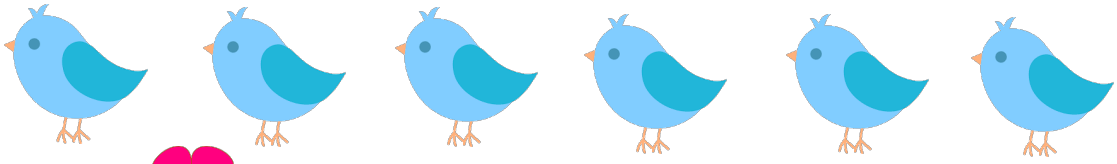

Which has more

How many 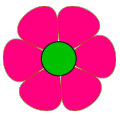 _____

How many 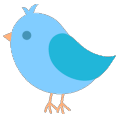 _____

How many more _____

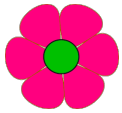

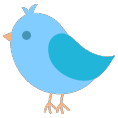

Which has more